Comparing Fractions to Decimals with Number Line

Name:

Use the number line to solve each problem.

1)

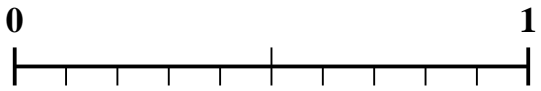

Which amount is larger, $\frac{1}{2}$ or .39 ?

2)

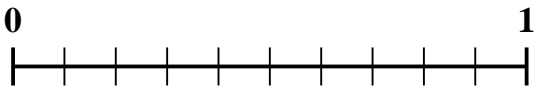

Which amount is larger, $\frac{9}{10}$ or .71 ?

3)

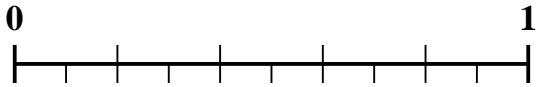

Which amount is larger, $\frac{3}{5}$ or .41 ?

4)

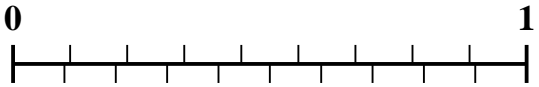

Which amount is larger, $\frac{8}{9}$ or .70 ?

5)

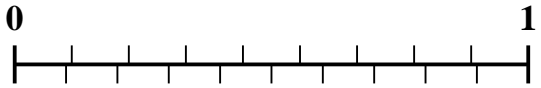

Which amount is larger, $\frac{7}{9}$ or .63 ?

6)

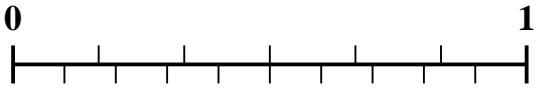

Which amount is larger, $\frac{4}{6}$ or .77 ?

7)

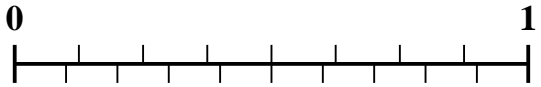

Which amount is larger, $\frac{1}{8}$ or .25 ?

8)

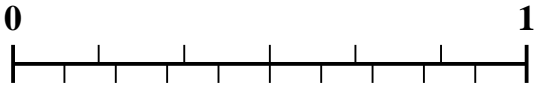

Which amount is larger, $\frac{5}{6}$ or .67 ?

9)

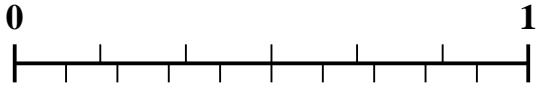

Which amount is larger, $\frac{2}{6}$ or .17 ?

10)

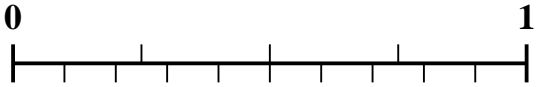

Which amount is larger, $\frac{3}{4}$ or .88 ?

Answers

1. _____
2. _____
3. _____
4. _____
5. _____
6. _____
7. _____
8. _____
9. _____
10. _____

1-10	90	80	70	60	50	40	30	20	10	0

Comparing Fractions to Decimals with Number Line

Name: **Answer Key**

Use the number line to solve each problem.

1)

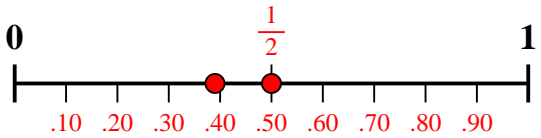

Which amount is larger, $^{1}/_{2}$ or .39 ?

2)

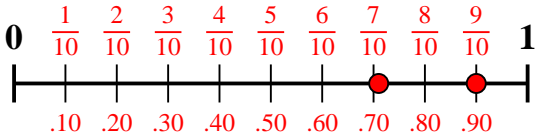

Which amount is larger, $^{9}/_{10}$ or .71 ?

3)

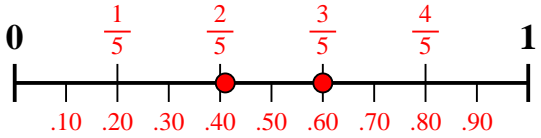

Which amount is larger, $^{3}/_{5}$ or .41 ?

4)

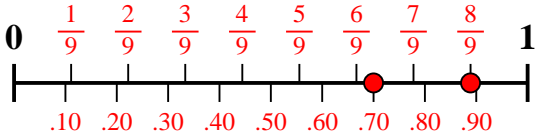

Which amount is larger, $^{8}/_{9}$ or .70 ?

5)

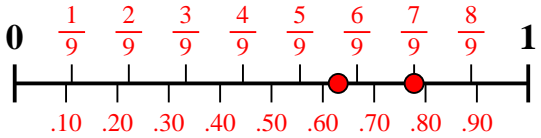

Which amount is larger, $^{7}/_{9}$ or .63 ?

6)

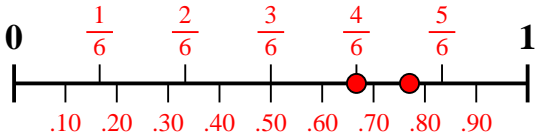

Which amount is larger, $^{4}/_{6}$ or .77 ?

7)

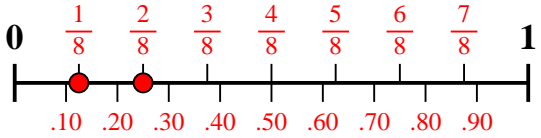

Which amount is larger, $^{1}/_{8}$ or .25 ?

8)

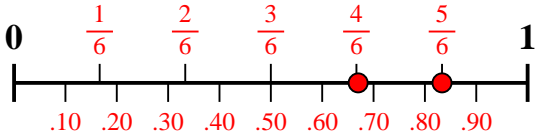

Which amount is larger, $^{5}/_{6}$ or .67 ?

9)

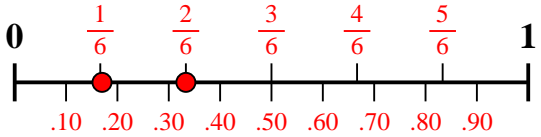

Which amount is larger, $^{2}/_{6}$ or .17 ?

10)

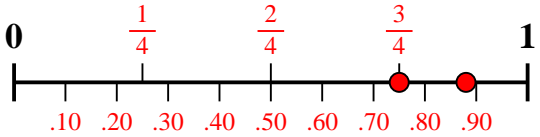

Which amount is larger, $^{3}/_{4}$ or .88 ?

Answers

1. $^{1}/_{2}$
2. $^{9}/_{10}$
3. $^{3}/_{5}$
4. $^{8}/_{9}$
5. $^{7}/_{9}$
6. .77
7. .25
8. $^{5}/_{6}$
9. $^{2}/_{6}$
10. .88

1-10	90	80	70	60	50	40	30	20	10	0

Comparing Fractions to Decimals with Number Line

Name:

Use the number line to solve each problem.

1)

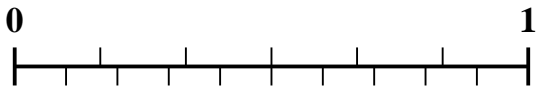

Which amount is larger, $^{3}/_{6}$ or .38 ?

2)

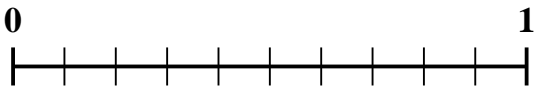

Which amount is larger, $^{4}/_{10}$ or .26 ?

3)

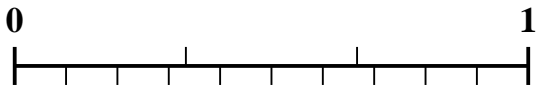

Which amount is larger, $^{1}/_{3}$ or .18 ?

4)

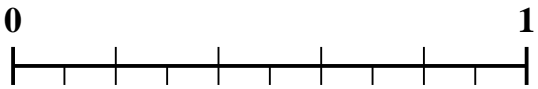

Which amount is larger, $^{3}/_{5}$ or .43 ?

5)

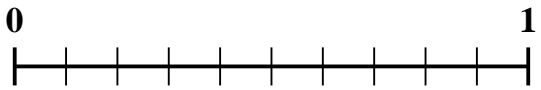

Which amount is larger, $^{3}/_{10}$ or .44 ?

6)

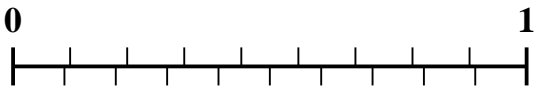

Which amount is larger, $^{7}/_{9}$ or .64 ?

7)

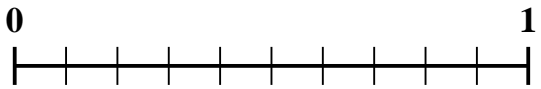

Which amount is larger, $^{1}/_{10}$ or .25 ?

8)

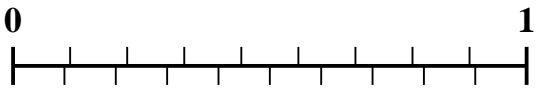

Which amount is larger, $^{4}/_{9}$ or .54 ?

9)

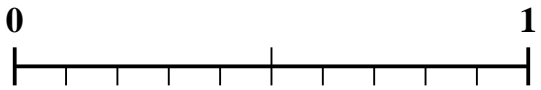

Which amount is larger, $^{1}/_{2}$ or .31 ?

10)

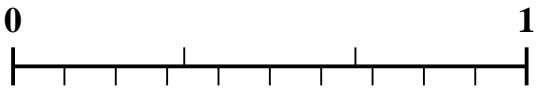

Which amount is larger, $^{2}/_{3}$ or .87 ?

Answers

1. _____
2. _____
3. _____
4. _____
5. _____
6. _____
7. _____
8. _____
9. _____
10. _____

1-10	90	80	70	60	50	40	30	20	10	0

Comparing Fractions to Decimals with Number Line Name: **Answer Key**

Use the number line to solve each problem.

1)

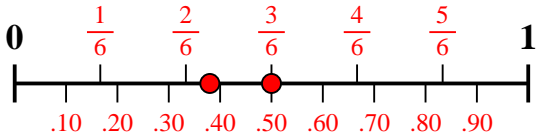

Which amount is larger, $^{3}/_{6}$ or .38 ?

2)

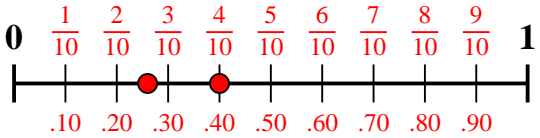

Which amount is larger, $^{4}/_{10}$ or .26 ?

3)

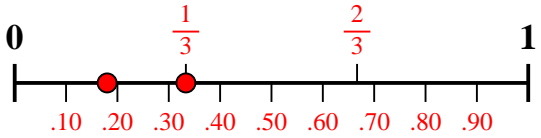

Which amount is larger, $^{1}/_{3}$ or .18 ?

4)

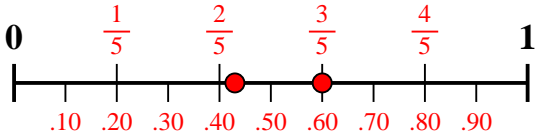

Which amount is larger, $^{3}/_{5}$ or .43 ?

5)

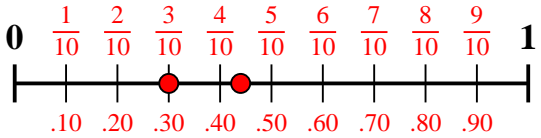

Which amount is larger, $^{3}/_{10}$ or .44 ?

6)

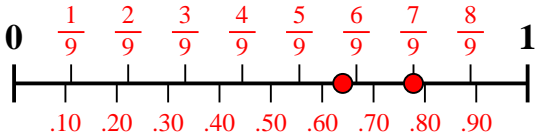

Which amount is larger, $^{7}/_{9}$ or .64 ?

7)

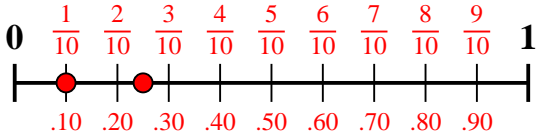

Which amount is larger, $^{1}/_{10}$ or .25 ?

8)

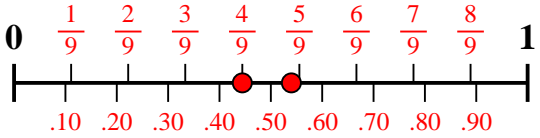

Which amount is larger, $^{4}/_{9}$ or .54 ?

9)

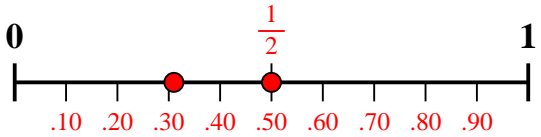

Which amount is larger, $^{1}/_{2}$ or .31 ?

10)

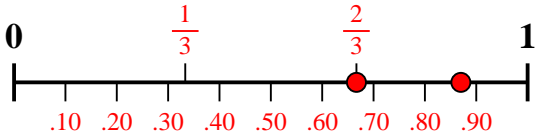

Which amount is larger, $^{2}/_{3}$ or .87 ?

Answers

1. $^{3}/_{6}$
2. $^{4}/_{10}$
3. $^{1}/_{3}$
4. $^{3}/_{5}$
5. .44
6. $^{7}/_{9}$
7. .25
8. .54
9. $^{1}/_{2}$
10. .87

1-10	90	80	70	60	50	40	30	20	10	0

Comparing Fractions to Decimals with Number Line

Name:

Use the number line to solve each problem.

1)

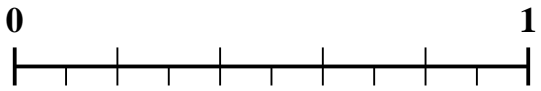

Which amount is larger, $^{2}/_{5}$ or .55 ?

2)

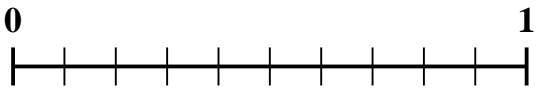

Which amount is larger, $^{1}/_{10}$ or .26 ?

3)

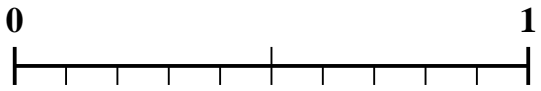

Which amount is larger, $^{1}/_{2}$ or .33 ?

4)

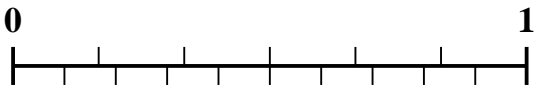

Which amount is larger, $^{1}/_{6}$ or .28 ?

5)

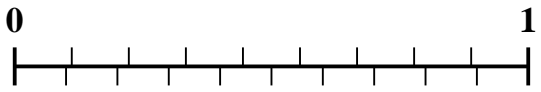

Which amount is larger, $^{6}/_{9}$ or .80 ?

6)

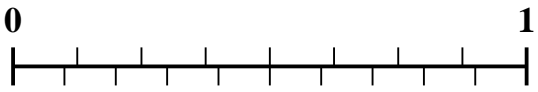

Which amount is larger, $^{1}/_{8}$ or .24 ?

7)

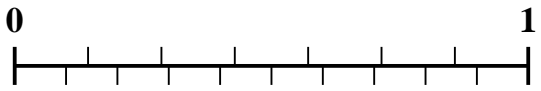

Which amount is larger, $^{2}/_{7}$ or .16 ?

8)

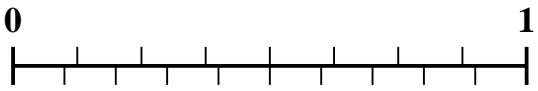

Which amount is larger, $^{6}/_{8}$ or .90 ?

9)

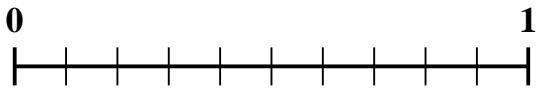

Which amount is larger, $^{8}/_{10}$ or .63 ?

10)

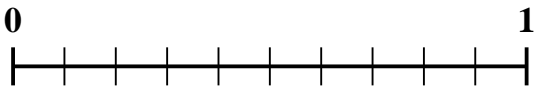

Which amount is larger, $^{2}/_{10}$ or .36 ?

Answers

1. _____
2. _____
3. _____
4. _____
5. _____
6. _____
7. _____
8. _____
9. _____
10. _____

1-10	90	80	70	60	50	40	30	20	10	0

Comparing Fractions to Decimals with Number Line Name: **Answer Key**

Use the number line to solve each problem.

1)

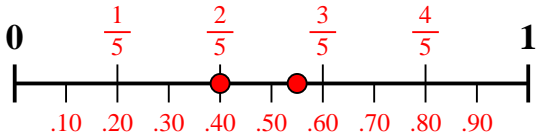

Which amount is larger, $^{2}/_{5}$ or .55 ?

2)

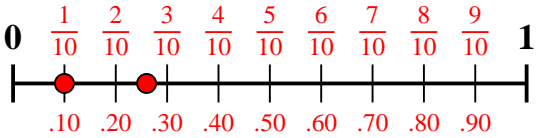

Which amount is larger, $^{1}/_{10}$ or .26 ?

3)

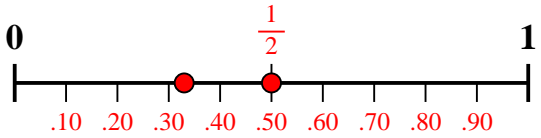

Which amount is larger, $^{1}/_{2}$ or .33 ?

4)

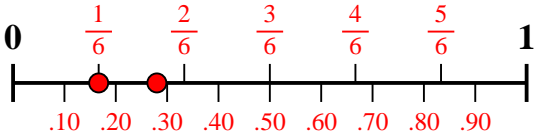

Which amount is larger, $^{1}/_{6}$ or .28 ?

5)

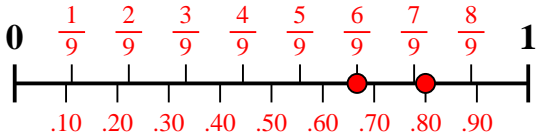

Which amount is larger, $^{6}/_{9}$ or .80 ?

6)

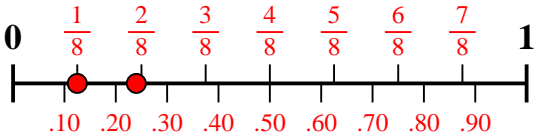

Which amount is larger, $^{1}/_{8}$ or .24 ?

7)

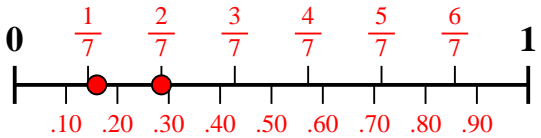

Which amount is larger, $^{2}/_{7}$ or .16 ?

8)

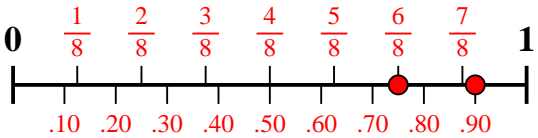

Which amount is larger, $^{6}/_{8}$ or .90 ?

9)

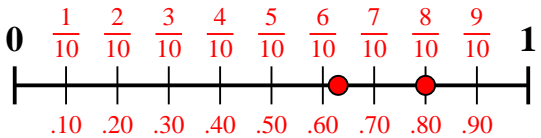

Which amount is larger, $^{8}/_{10}$ or .63 ?

10)

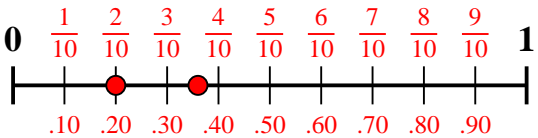

Which amount is larger, $^{2}/_{10}$ or .36 ?

Answers

1. .55
2. .26
3. $^{1}/_{2}$
4. .28
5. .80
6. .24
7. $^{2}/_{7}$
8. .90
9. $^{8}/_{10}$
10. .36

1-10	90	80	70	60	50	40	30	20	10	0

Comparing Fractions to Decimals with Number Line

Name:

Use the number line to solve each problem.

1)

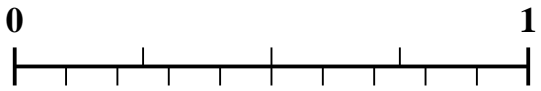

Which amount is larger, $^{2}/_{4}$ or .70 ?

2)

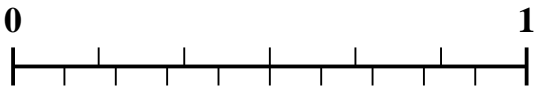

Which amount is larger, $^{3}/_{6}$ or .62 ?

3)

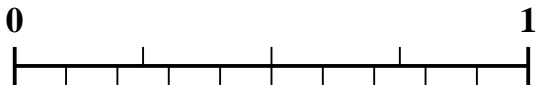

Which amount is larger, $^{3}/_{4}$ or .63 ?

4)

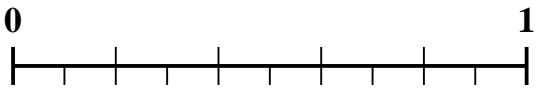

Which amount is larger, $^{4}/_{5}$ or .68 ?

5)

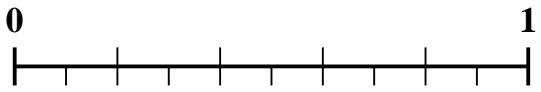

Which amount is larger, $^{3}/_{5}$ or .41 ?

6)

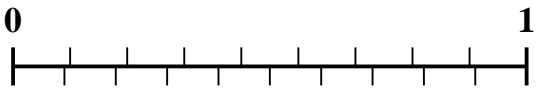

Which amount is larger, $^{7}/_{9}$ or .61 ?

7)

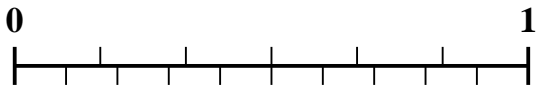

Which amount is larger, $^{1}/_{6}$ or .32 ?

8)

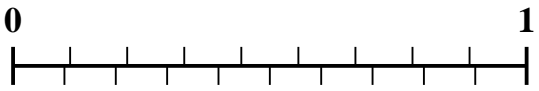

Which amount is larger, $^{6}/_{9}$ or .77 ?

9)

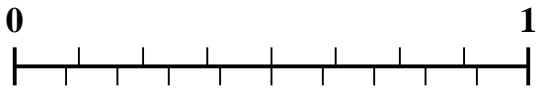

Which amount is larger, $^{5}/_{8}$ or .49 ?

10)

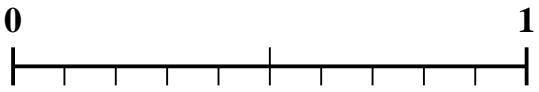

Which amount is larger, $^{1}/_{2}$ or .33 ?

Answers

1. _____
2. _____
3. _____
4. _____
5. _____
6. _____
7. _____
8. _____
9. _____
10. _____

1-10	90	80	70	60	50	40	30	20	10	0

Comparing Fractions to Decimals with Number Line

Name: **Answer Key**

Use the number line to solve each problem.

1)

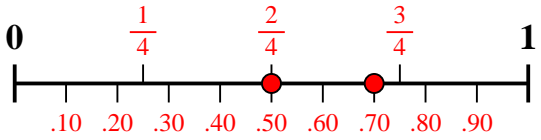

Which amount is larger, $^{2}/_{4}$ or .70 ?

2)

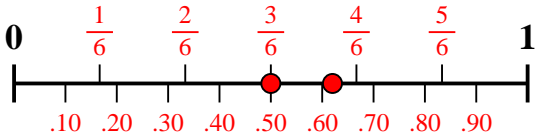

Which amount is larger, $^{3}/_{6}$ or .62 ?

3)

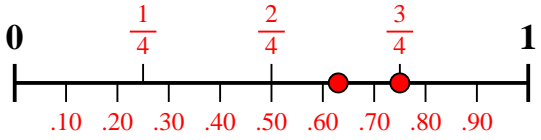

Which amount is larger, $^{3}/_{4}$ or .63 ?

4)

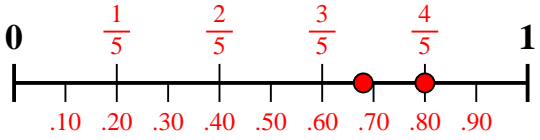

Which amount is larger, $^{4}/_{5}$ or .68 ?

5)

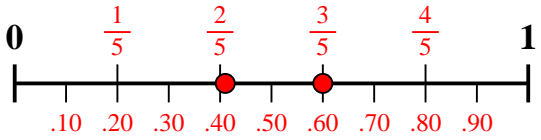

Which amount is larger, $^{3}/_{5}$ or .41 ?

6)

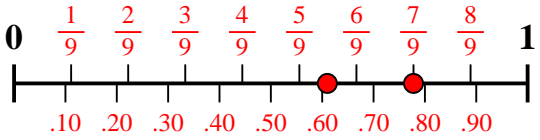

Which amount is larger, $^{7}/_{9}$ or .61 ?

7)

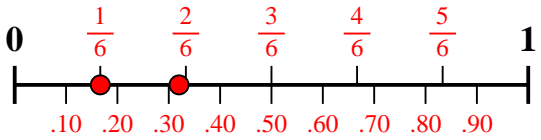

Which amount is larger, $^{1}/_{6}$ or .32 ?

8)

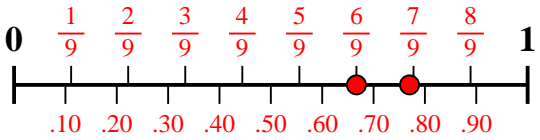

Which amount is larger, $^{6}/_{9}$ or .77 ?

9)

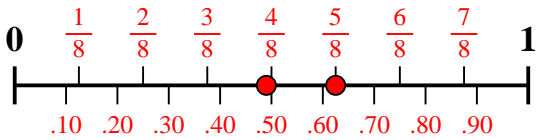

Which amount is larger, $^{5}/_{8}$ or .49 ?

10)

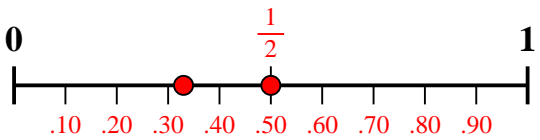

Which amount is larger, $^{1}/_{2}$ or .33 ?

Answers

1. .70
2. .62
3. $^{3}/_{4}$
4. $^{4}/_{5}$
5. $^{3}/_{5}$
6. $^{7}/_{9}$
7. .32
8. .77
9. $^{5}/_{8}$
10. $^{1}/_{2}$

1-10	90	80	70	60	50	40	30	20	10	0

Comparing Fractions to Decimals with Number Line

Name:

Use the number line to solve each problem.

1)

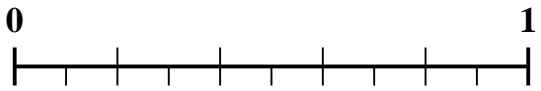

Which amount is larger, $^{4}/_{5}$ or .90 ?

2)

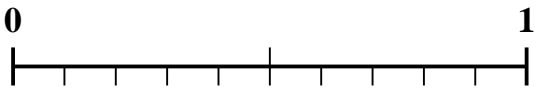

Which amount is larger, $^{1}/_{2}$ or .68 ?

3)

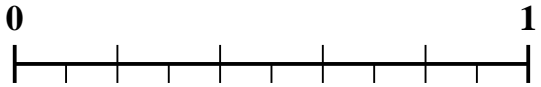

Which amount is larger, $^{2}/_{5}$ or .59 ?

4)

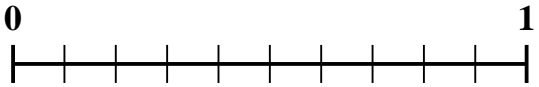

Which amount is larger, $^{5}/_{10}$ or .33 ?

5)

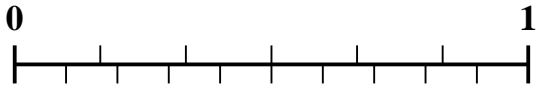

Which amount is larger, $^{4}/_{6}$ or .82 ?

6)

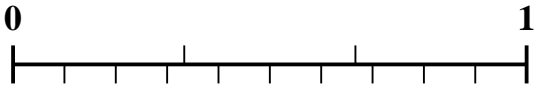

Which amount is larger, $^{1}/_{3}$ or .14 ?

7)

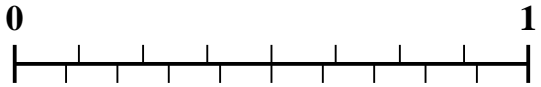

Which amount is larger, $^{5}/_{8}$ or .76 ?

8)

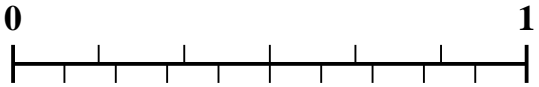

Which amount is larger, $^{2}/_{6}$ or .17 ?

9)

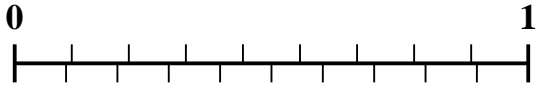

Which amount is larger, $^{3}/_{9}$ or .53 ?

10)

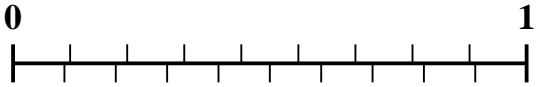

Which amount is larger, $^{1}/_{9}$ or .31 ?

Answers

1. _____
2. _____
3. _____
4. _____
5. _____
6. _____
7. _____
8. _____
9. _____
10. _____

1-10	90	80	70	60	50	40	30	20	10	0

Comparing Fractions to Decimals with Number Line Name: **Answer Key**

Use the number line to solve each problem.

1)

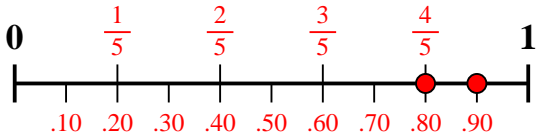

Which amount is larger, $^{4}/_{5}$ or .90 ?

2)

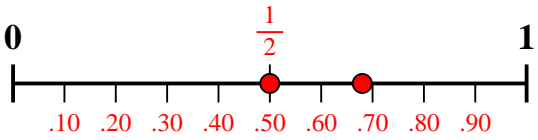

Which amount is larger, $^{1}/_{2}$ or .68 ?

3)

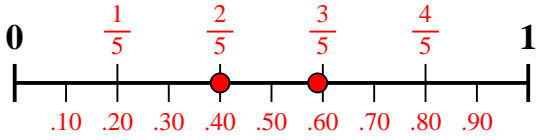

Which amount is larger, $^{2}/_{5}$ or .59 ?

4)

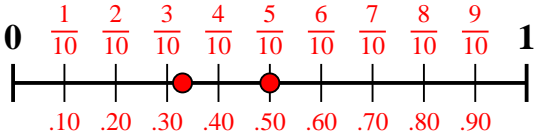

Which amount is larger, $^{5}/_{10}$ or .33 ?

5)

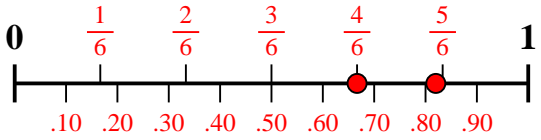

Which amount is larger, $^{4}/_{6}$ or .82 ?

6)

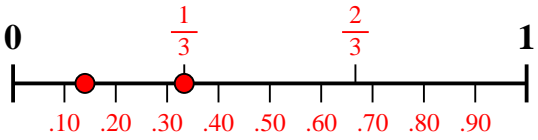

Which amount is larger, $^{1}/_{3}$ or .14 ?

7)

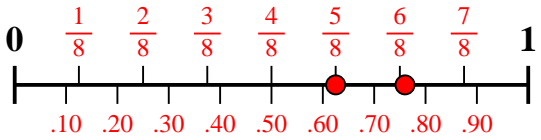

Which amount is larger, $^{5}/_{8}$ or .76 ?

8)

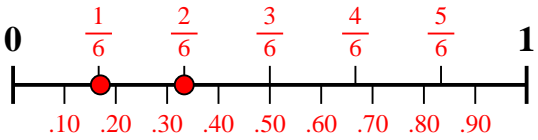

Which amount is larger, $^{2}/_{6}$ or .17 ?

9)

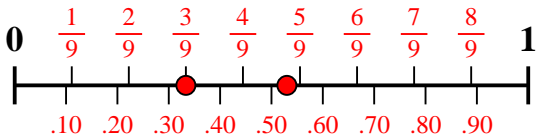

Which amount is larger, $^{3}/_{9}$ or .53 ?

10)

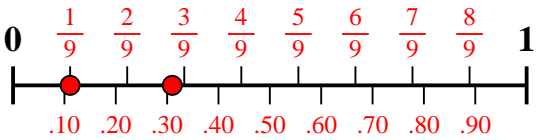

Which amount is larger, $^{1}/_{9}$ or .31 ?

Answers

1. .90
2. .68
3. .59
4. $^{5}/_{10}$
5. .82
6. $^{1}/_{3}$
7. .76
8. $^{2}/_{6}$
9. .53
10. .31

1-10	90	80	70	60	50	40	30	20	10	0

Comparing Fractions to Decimals with Number Line

Name:

Use the number line to solve each problem.

1)

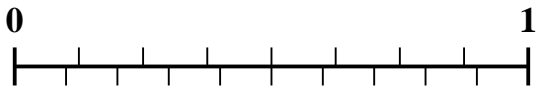

Which amount is larger, $^{4}/_{8}$ or .69 ?

2)

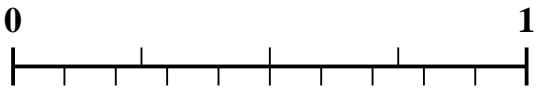

Which amount is larger, $^{2}/_{4}$ or .66 ?

3)

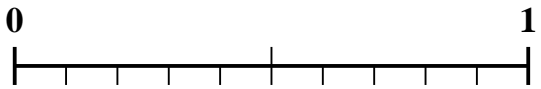

Which amount is larger, $^{1}/_{2}$ or .31 ?

4)

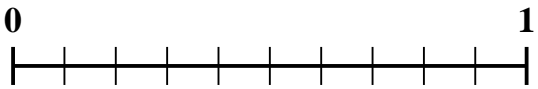

Which amount is larger, $^{4}/_{10}$ or .50 ?

5)

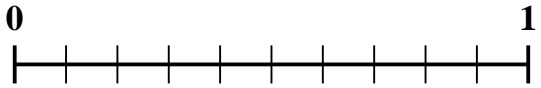

Which amount is larger, $^{6}/_{10}$ or .76 ?

6)

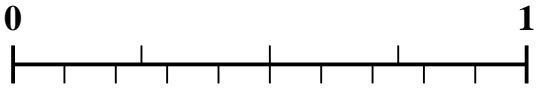

Which amount is larger, $^{1}/_{4}$ or .12 ?

7)

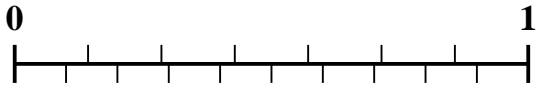

Which amount is larger, $^{2}/_{7}$ or .42 ?

8)

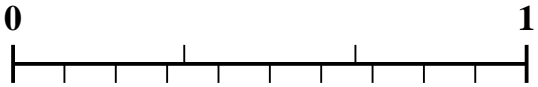

Which amount is larger, $^{2}/_{3}$ or .87 ?

9)

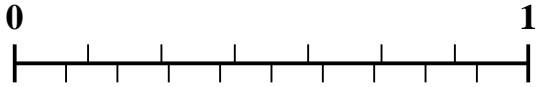

Which amount is larger, $^{6}/_{7}$ or .66 ?

10)

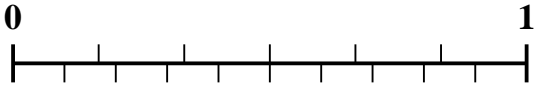

Which amount is larger, $^{3}/_{6}$ or .62 ?

Answers

1. _____
2. _____
3. _____
4. _____
5. _____
6. _____
7. _____
8. _____
9. _____
10. _____

1-10	90	80	70	60	50	40	30	20	10	0

Comparing Fractions to Decimals with Number Line Name: **Answer Key**

Use the number line to solve each problem.

1)

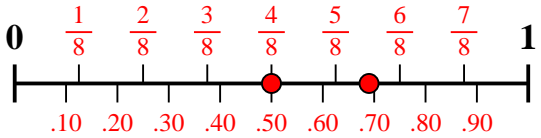

Which amount is larger, $^{4}/_{8}$ or .69 ?

2)

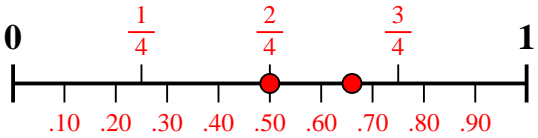

Which amount is larger, $^{2}/_{4}$ or .66 ?

3)

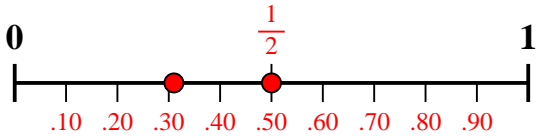

Which amount is larger, $^{1}/_{2}$ or .31 ?

4)

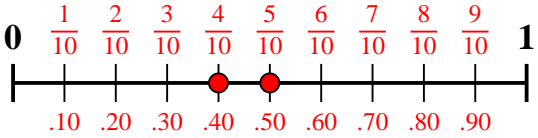

Which amount is larger, $^{4}/_{10}$ or .50 ?

5)

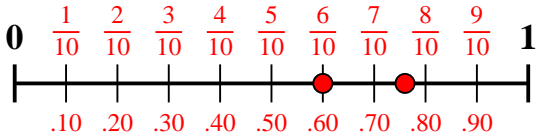

Which amount is larger, $^{6}/_{10}$ or .76 ?

6)

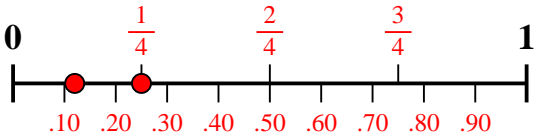

Which amount is larger, $^{1}/_{4}$ or .12 ?

7)

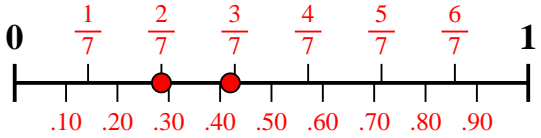

Which amount is larger, $^{2}/_{7}$ or .42 ?

8)

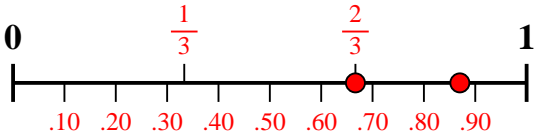

Which amount is larger, $^{2}/_{3}$ or .87 ?

9)

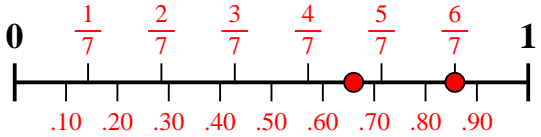

Which amount is larger, $^{6}/_{7}$ or .66 ?

10)

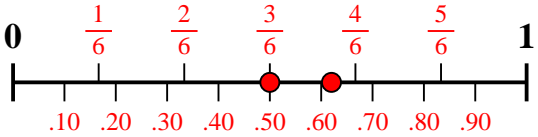

Which amount is larger, $^{3}/_{6}$ or .62 ?

Answers

1. .69
2. .66
3. $^{1}/_{2}$
4. .50
5. .76
6. $^{1}/_{4}$
7. .42
8. .87
9. $^{6}/_{7}$
10. .62

1-10	90	80	70	60	50	40	30	20	10	0

Comparing Fractions to Decimals with Number Line

Name:

Use the number line to solve each problem.

1)

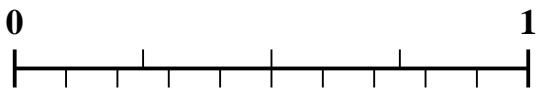

Which amount is larger, $^{1}/_{4}$ or .43 ?

2)

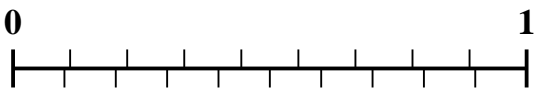

Which amount is larger, $^{3}/_{9}$ or .50 ?

3)

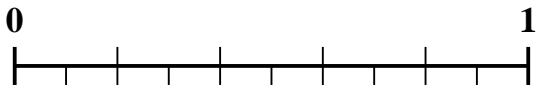

Which amount is larger, $^{3}/_{5}$ or .42 ?

4)

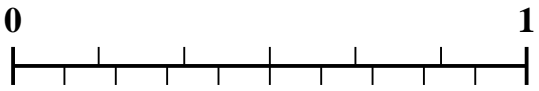

Which amount is larger, $^{3}/_{6}$ or .64 ?

5)

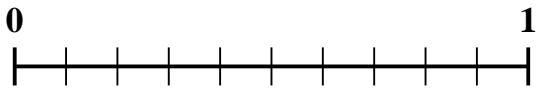

Which amount is larger, $^{5}/_{10}$ or .69 ?

6)

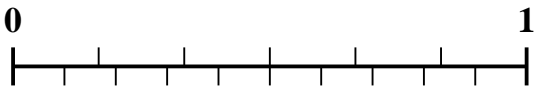

Which amount is larger, $^{5}/_{6}$ or .70 ?

7)

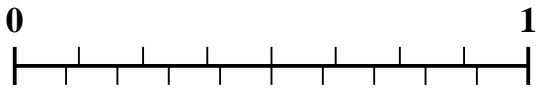

Which amount is larger, $^{5}/_{8}$ or .46 ?

8)

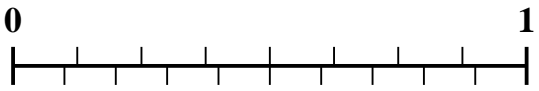

Which amount is larger, $^{3}/_{8}$ or .56 ?

9)

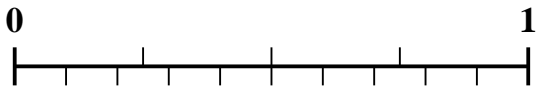

Which amount is larger, $^{2}/_{4}$ or .37 ?

10)

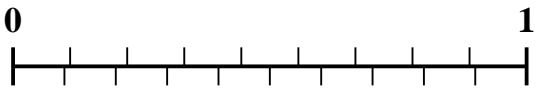

Which amount is larger, $^{4}/_{9}$ or .24 ?

Answers

1. _____
2. _____
3. _____
4. _____
5. _____
6. _____
7. _____
8. _____
9. _____
10. _____

1-10	90	80	70	60	50	40	30	20	10	0

Comparing Fractions to Decimals with Number Line Name: **Answer Key**

Use the number line to solve each problem.

1)

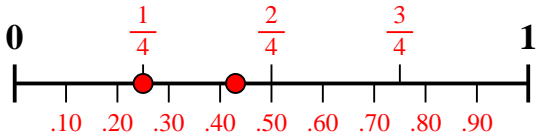

Which amount is larger, $^{1}/_{4}$ or .43 ?

2)

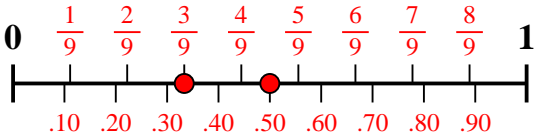

Which amount is larger, $^{3}/_{9}$ or .50 ?

3)

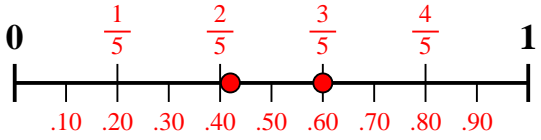

Which amount is larger, $^{3}/_{5}$ or .42 ?

4)

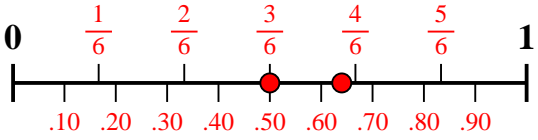

Which amount is larger, $^{3}/_{6}$ or .64 ?

5)

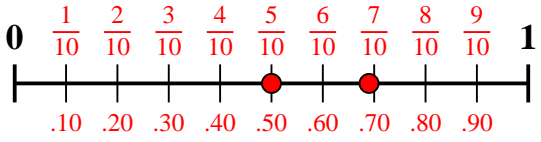

Which amount is larger, $^{5}/_{10}$ or .69 ?

6)

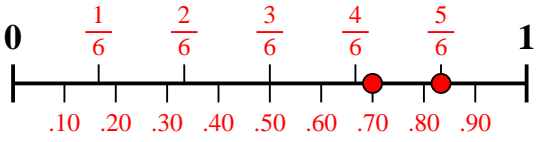

Which amount is larger, $^{5}/_{6}$ or .70 ?

7)

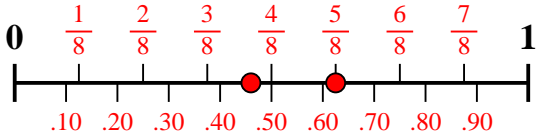

Which amount is larger, $^{5}/_{8}$ or .46 ?

8)

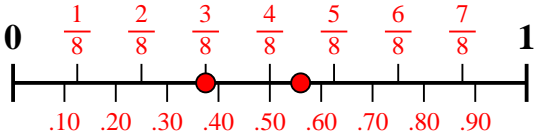

Which amount is larger, $^{3}/_{8}$ or .56 ?

9)

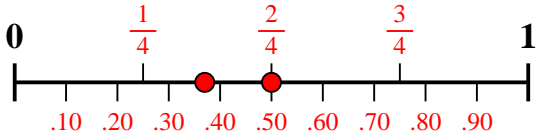

Which amount is larger, $^{2}/_{4}$ or .37 ?

10)

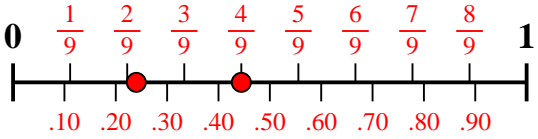

Which amount is larger, $^{4}/_{9}$ or .24 ?

Answers

1. .43
2. .50
3. $^{3}/_{5}$
4. .64
5. .69
6. $^{5}/_{6}$
7. $^{5}/_{8}$
8. .56
9. $^{2}/_{4}$
10. $^{4}/_{9}$

1-10	90	80	70	60	50	40	30	20	10	0

Comparing Fractions to Decimals with Number Line

Name:

Use the number line to solve each problem.

1)

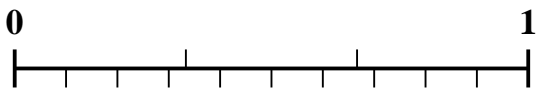

Which amount is larger, $^{2}/_{3}$ or .56 ?

2)

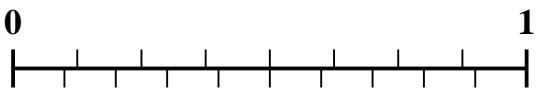

Which amount is larger, $^{3}/_{8}$ or .56 ?

3)

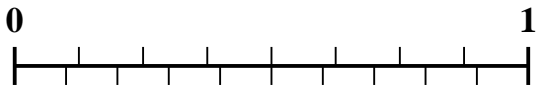

Which amount is larger, $^{4}/_{8}$ or .62 ?

4)

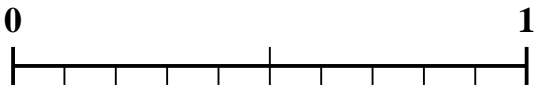

Which amount is larger, $^{1}/_{2}$ or .68 ?

5)

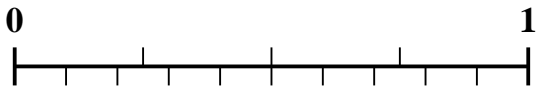

Which amount is larger, $^{1}/_{4}$ or .14 ?

6)

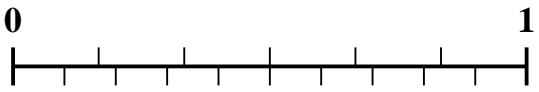

Which amount is larger, $^{4}/_{6}$ or .84 ?

7)

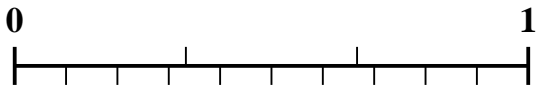

Which amount is larger, $^{1}/_{3}$ or .13 ?

8)

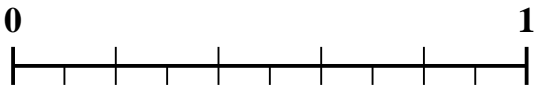

Which amount is larger, $^{1}/_{5}$ or .34 ?

9)

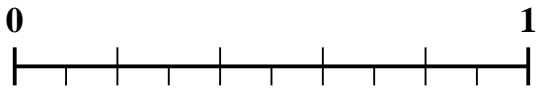

Which amount is larger, $^{2}/_{5}$ or .60 ?

10)

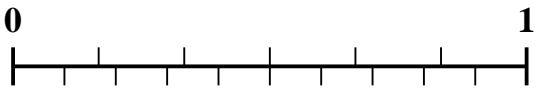

Which amount is larger, $^{1}/_{6}$ or .35 ?

Answers

1. _____
2. _____
3. _____
4. _____
5. _____
6. _____
7. _____
8. _____
9. _____
10. _____

1-10	90	80	70	60	50	40	30	20	10	0

Comparing Fractions to Decimals with Number Line Name: **Answer Key**

Use the number line to solve each problem.

1)

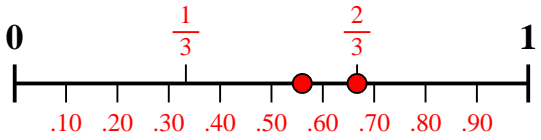

Which amount is larger, $^{2}/_{3}$ or .56 ?

2)

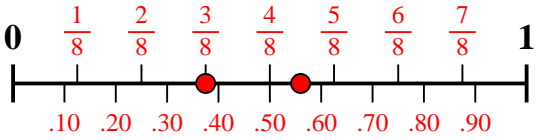

Which amount is larger, $^{3}/_{8}$ or .56 ?

3)

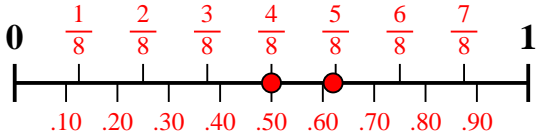

Which amount is larger, $^{4}/_{8}$ or .62 ?

4)

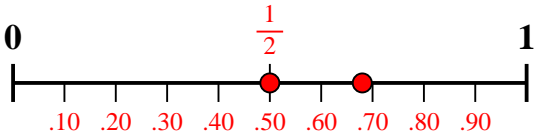

Which amount is larger, $^{1}/_{2}$ or .68 ?

5)

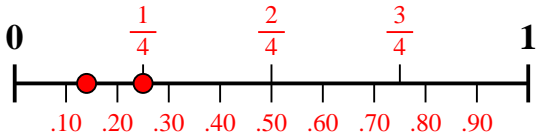

Which amount is larger, $^{1}/_{4}$ or .14 ?

6)

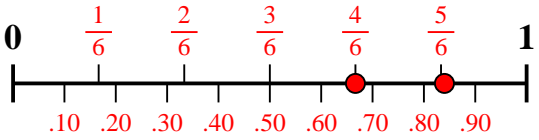

Which amount is larger, $^{4}/_{6}$ or .84 ?

7)

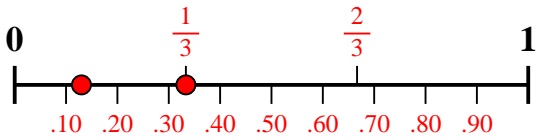

Which amount is larger, $^{1}/_{3}$ or .13 ?

8)

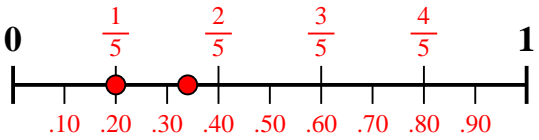

Which amount is larger, $^{1}/_{5}$ or .34 ?

9)

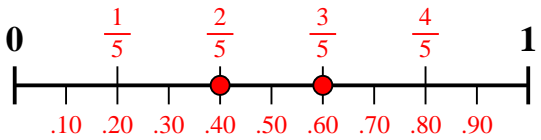

Which amount is larger, $^{2}/_{5}$ or .60 ?

10)

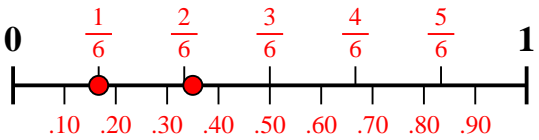

Which amount is larger, $^{1}/_{6}$ or .35 ?

Answers

1. $^{2}/_{3}$
2. .56
3. .62
4. .68
5. $^{1}/_{4}$
6. .84
7. $^{1}/_{3}$
8. .34
9. .60
10. .35

1-10	90	80	70	60	50	40	30	20	10	0

Comparing Fractions to Decimals with Number Line

Name:

Use the number line to solve each problem.

1)

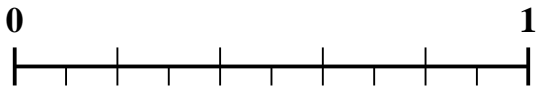

Which amount is larger, $^{2}/_{5}$ or .24 ?

2)

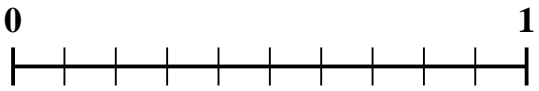

Which amount is larger, $^{2}/_{10}$ or .40 ?

3)

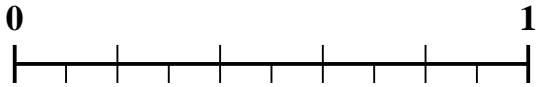

Which amount is larger, $^{3}/_{5}$ or .40 ?

4)

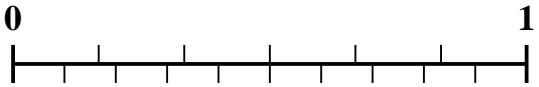

Which amount is larger, $^{4}/_{6}$ or .53 ?

5)

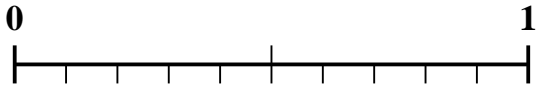

Which amount is larger, $^{1}/_{2}$ or .61 ?

6)

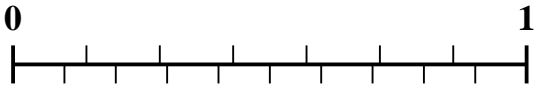

Which amount is larger, $^{6}/_{7}$ or .76 ?

7)

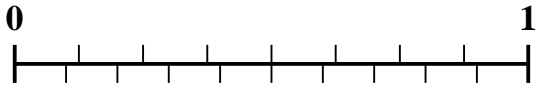

Which amount is larger, $^{2}/_{8}$ or .43 ?

8)

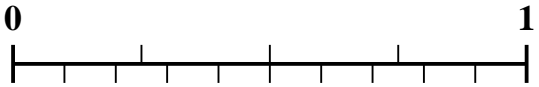

Which amount is larger, $^{1}/_{4}$ or .15 ?

9)

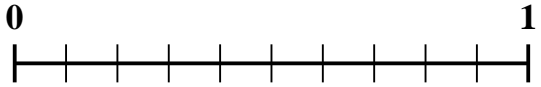

Which amount is larger, $^{6}/_{10}$ or .45 ?

10)

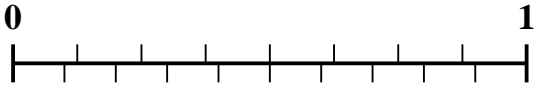

Which amount is larger, $^{7}/_{8}$ or .71 ?

Answers

1. _____
2. _____
3. _____
4. _____
5. _____
6. _____
7. _____
8. _____
9. _____
10. _____

1-10	90	80	70	60	50	40	30	20	10	0

Comparing Fractions to Decimals with Number Line

Name: **Answer Key**

Use the number line to solve each problem.

1)

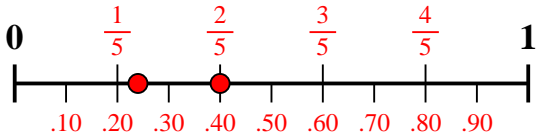

Which amount is larger, $^{2}/_{5}$ or .24 ?

2)

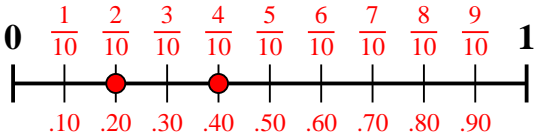

Which amount is larger, $^{2}/_{10}$ or .40 ?

3)

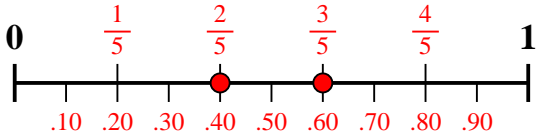

Which amount is larger, $^{3}/_{5}$ or .40 ?

4)

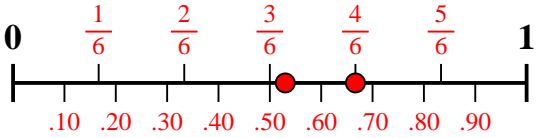

Which amount is larger, $^{4}/_{6}$ or .53 ?

5)

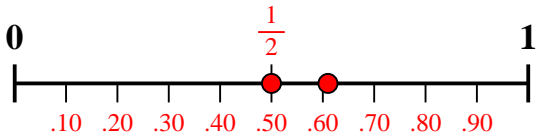

Which amount is larger, $^{1}/_{2}$ or .61 ?

6)

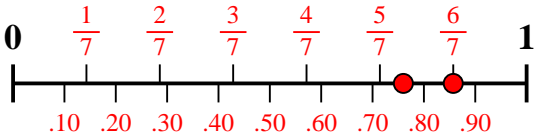

Which amount is larger, $^{6}/_{7}$ or .76 ?

7)

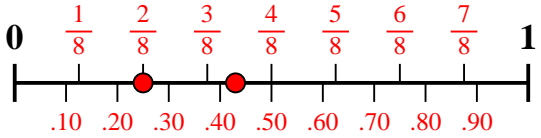

Which amount is larger, $^{2}/_{8}$ or .43 ?

8)

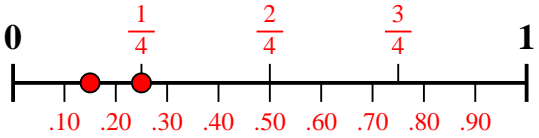

Which amount is larger, $^{1}/_{4}$ or .15 ?

9)

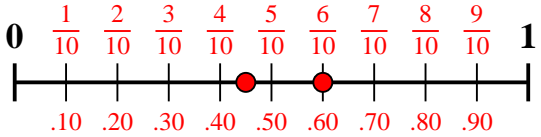

Which amount is larger, $^{6}/_{10}$ or .45 ?

10)

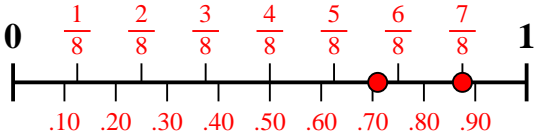

Which amount is larger, $^{7}/_{8}$ or .71 ?

Answers

1. $^{2}/_{5}$
2. .40
3. $^{3}/_{5}$
4. $^{4}/_{6}$
5. .61
6. $^{6}/_{7}$
7. .43
8. $^{1}/_{4}$
9. $^{6}/_{10}$
10. $^{7}/_{8}$

1-10	90	80	70	60	50	40	30	20	10	0

Comparing Fractions to Decimals with Number Line

Name:

Use the number line to solve each problem.

1)

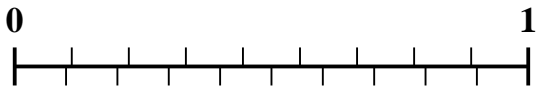

Which amount is larger, $^{7}/_{9}$ or .58 ?

2)

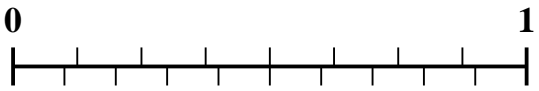

Which amount is larger, $^{4}/_{8}$ or .40 ?

3)

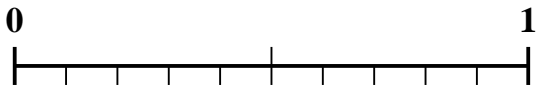

Which amount is larger, $^{1}/_{2}$ or .61 ?

4)

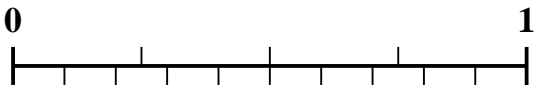

Which amount is larger, $^{2}/_{4}$ or .70 ?

5)

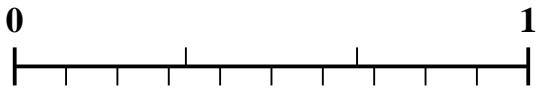

Which amount is larger, $^{1}/_{3}$ or .20 ?

6)

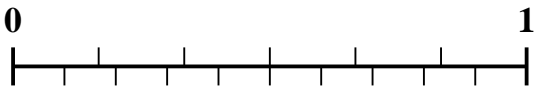

Which amount is larger, $^{4}/_{6}$ or .47 ?

7)

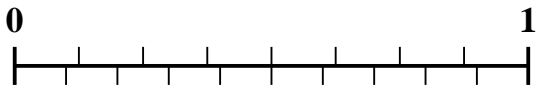

Which amount is larger, $^{6}/_{8}$ or .88 ?

8)

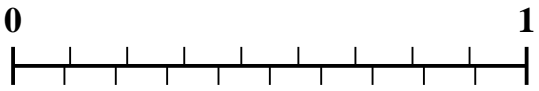

Which amount is larger, $^{4}/_{9}$ or .31 ?

9)

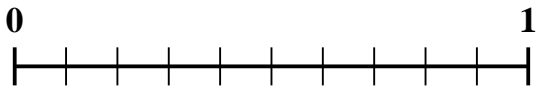

Which amount is larger, $^{4}/_{10}$ or .57 ?

10)

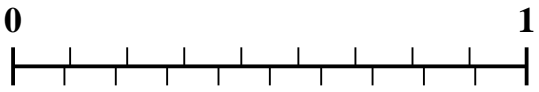

Which amount is larger, $^{2}/_{9}$ or .34 ?

Answers

1. _____
2. _____
3. _____
4. _____
5. _____
6. _____
7. _____
8. _____
9. _____
10. _____

1-10	90	80	70	60	50	40	30	20	10	0

Comparing Fractions to Decimals with Number Line Name: **Answer Key**

Use the number line to solve each problem.

1)

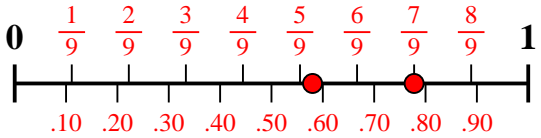

Which amount is larger, $^{7}/_{9}$ or .58 ?

2)

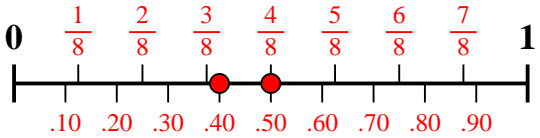

Which amount is larger, $^{4}/_{8}$ or .40 ?

3)

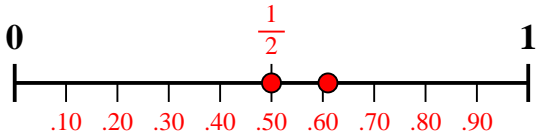

Which amount is larger, $^{1}/_{2}$ or .61 ?

4)

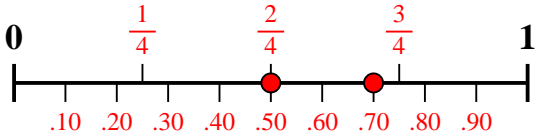

Which amount is larger, $^{2}/_{4}$ or .70 ?

5)

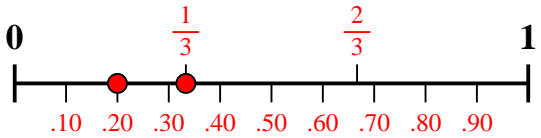

Which amount is larger, $^{1}/_{3}$ or .20 ?

6)

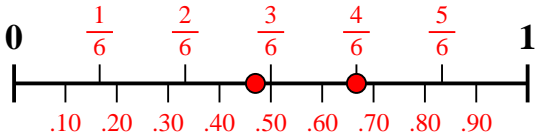

Which amount is larger, $^{4}/_{6}$ or .47 ?

7)

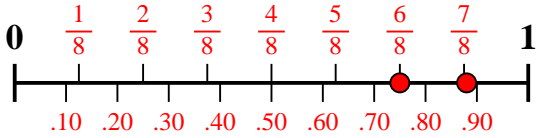

Which amount is larger, $^{6}/_{8}$ or .88 ?

8)

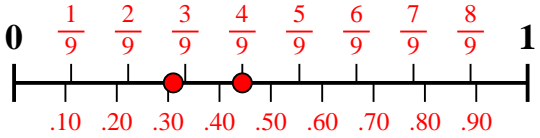

Which amount is larger, $^{4}/_{9}$ or .31 ?

9)

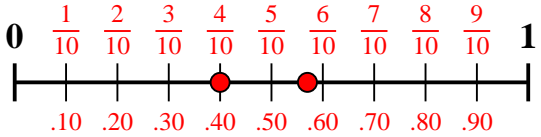

Which amount is larger, $^{4}/_{10}$ or .57 ?

10)

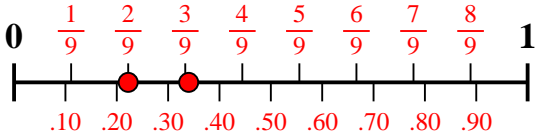

Which amount is larger, $^{2}/_{9}$ or .34 ?

Answers

1. $^{7}/_{9}$
2. $^{4}/_{8}$
3. .61
4. .70
5. $^{1}/_{3}$
6. $^{4}/_{6}$
7. .88
8. $^{4}/_{9}$
9. .57
10. .34

1-10	90	80	70	60	50	40	30	20	10	0